DBSSSV
I, S2,025

MATHEMATICS

MARK: 40
TIME: 2 Hrs

Name:..... Class & Div ..... Roll No.....

Marks Scored		Signature of the Invigilator	
Max. Marks		Signature of the Parent	

Question 1

Choose the correct answer to the questions from the given options. **[5]**

(i) There are ---------- numbers on the face of a clock.

(a) 2 (b) 10 (c) 11 (d) 12

(ii) A clock has ----- hands.

(a) 12 (b) 1 (c) 2 (d) 10

(iii) The long hand of a clock shows the -------.

(a) hours (b) clock (c) minutes (d) time

(iv) Choose the correct subtraction statement. ----------

(a) 10-0=0 (b) 10-0=10 (c) 10-1=10 (d) 10-10=1

(v) Tick the device that is used to tell the time.

(a) 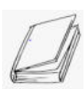 (b) 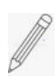 (c) 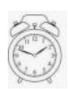 (d) 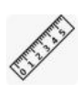

(vi) A square has ---- sides.

(a) 3 (b) 4 (c) 0 (d) 2

(vii) Tick the shape of your Maths textbook.

(a) 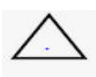 (b) 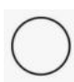 (c) 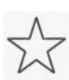 (d) 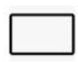

(viii) A triangle has ---- corners.

(a) 1 (b) 2 (c) 4 (d) 3

(ix)

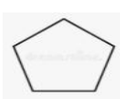

Count and tick the number of straight lines in the given figure

(a) 4 (b) 5 (c) 2 (d) 10

(x) Tick the heaviest object.

(a) 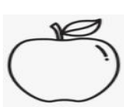 (b) 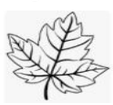 (c) 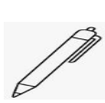 (d) 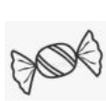

Question 2

(i) **Fill in the blanks.** **[7]**

(a) If the hour hand is at 9 and the minute hand is at 12, then the time is --------.

(b) 15 - 8 = -----

(c) A ---------- is a plane shape having four sides.

(d) If the clock shows 3 o'clock, then the hour hand is at ---- and the minute hand is at -----.

(e) If the minute hand is at 12 and the hour hand is at 6, then the time is ---------.

(f) The short hand of a clock is called the ---------- hand.

(g) Your Maths question paper is in the shape of a ----------.

(ii) **Match the following.** **[2]**

(a) 75 - 1	1
(b) 75 - 74	74
(c) 75 - 75	75
(d) 75 - 0	0

Question 3

(i) Tom is a student of class 1. The teacher assigned a task in class related to subtraction. Help Tom to complete it. **[3]**

(a) 97 - 25 = -----

(b) 86 - 31 = -----

(c) 73 - 60 = -----

(ii) Use your drawing skills to show the subtraction fact using pictures. **[2]**

(a) 10 - 7 = -----

_____

(b) 5 - 3 = -----

_____

(iii) There were 15 kites in a box. Angel took away 9 kites. How many kites are left in the box? **[1]**

_____

Question 4

(i) Neatly draw the following plane shapes and write down the number of sides and corners for each one. **[4]**

(a) Rectangle (b) Circle

sides = ---- sides = ----

corners = ---- corners = ----

(ii) Observe the pattern carefully, complete the next two figures and write the type **(Increasing or Repeating).** **[4]**

(a)

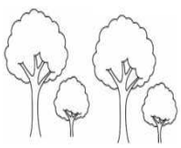

---------- , ----------

Type: ----------

(b)

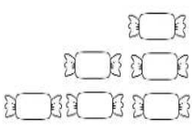

---------- , ----------

Type: ----------

Question 5

(i) **Tick the object which has more capacity.** **[1]**

(a)

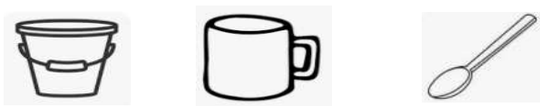

(b)

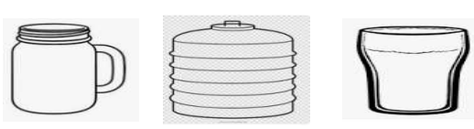

(ii) **Tick the shortest object.** **[1]**

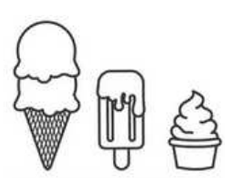

(a)

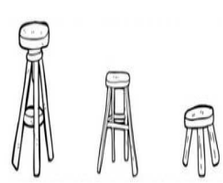

(b)

(iii)

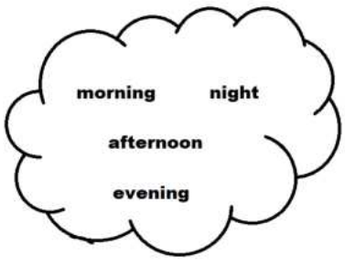

The cloud given below consists of parts of the day. Help Ryan complete the sentence using the correct part of the day. **[2]**

(a) My family goes for a walk in the ----------.

(b) I brush my teeth in the ----------.

(c) We can see the twinkling stars at ----------.

(d) We play outside in the ----------.

Question 6

(i)

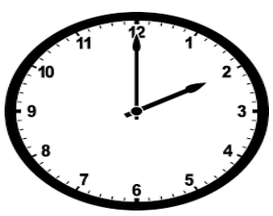

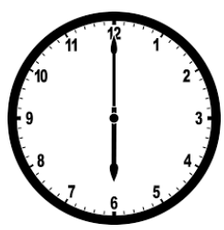

Look at the clock given below and help Pinky read and write the time correctly. **[2]**

a) ---------- (b) ----------

(ii) Compare the weights of the given objects and fill in the blanks using ***heavier or lighter.*** **[2]**

(a) A school bag is ---------- than a pencil box.

(b) A balloon is ---------- than a football.

(iii) Teacher gave Tammana an assignment to draw the clock and mark the time. Can you help her mark the time correctly. **[4]**

(a)

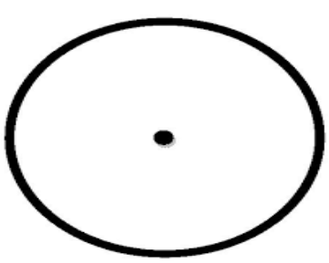

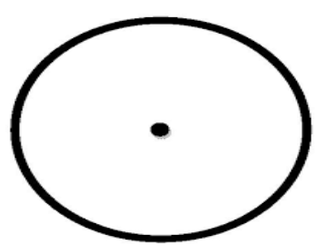

9 o'clock **(b) 5 o'clock**

_____ _____

_____ _____

******